Writing Equations Using Arrays 1

Write the equations for the arrays below.

1. 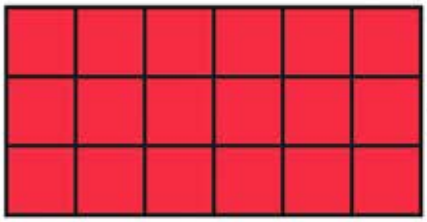

2. 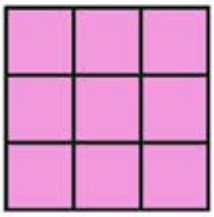

3. 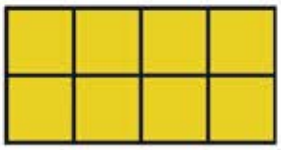

4. 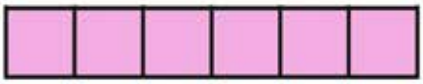

5. 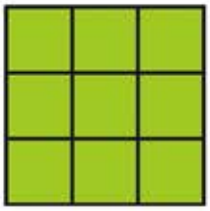

6. 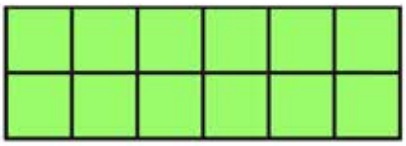